Name: _____ Date: _____

Ms.Stromgren *Math 8*

A3 - Hundred Grids

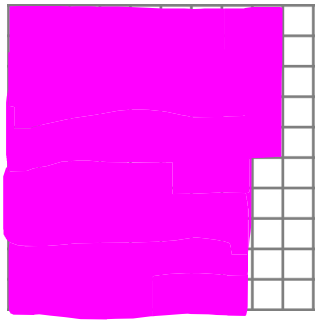

1

85%

2

18.5%

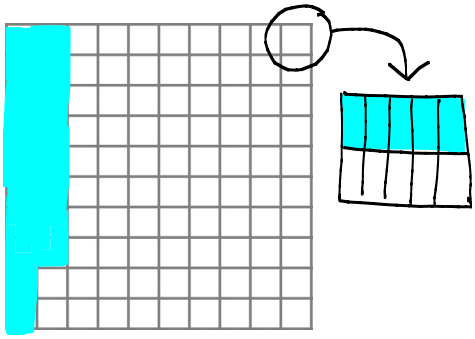

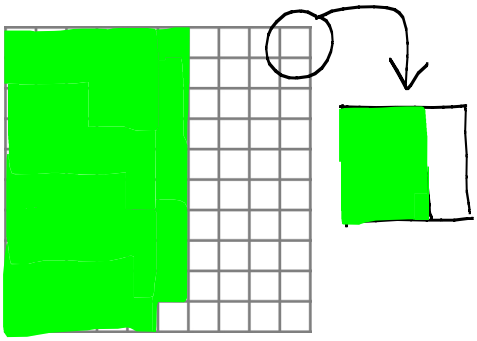

3

$59\frac{2}{3}\%$

4

$\frac{5}{7}\%$

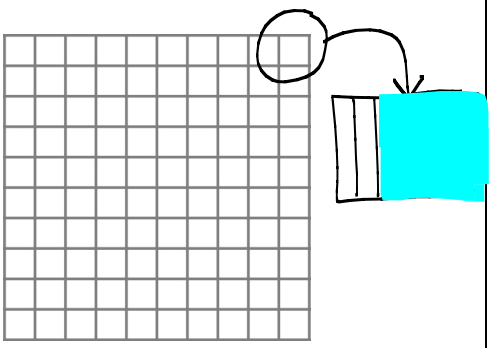

5

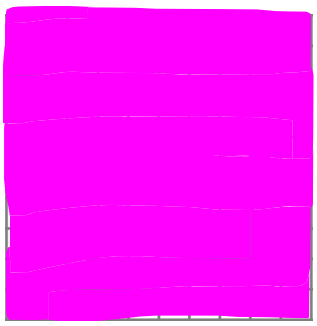

132%

SAME

6

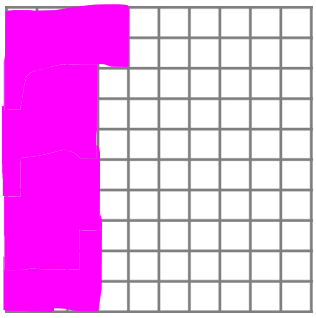

7

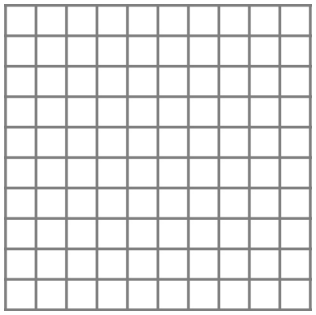

8

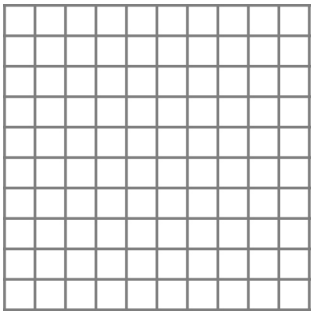

Name: _____ Date: _____

9	10
11	12
13	14
15	16

Copyright © McGraw-Hill Ryerson, 2006