Name: _____

Date: _____ Block: _____

4.2 Worksheet #2 Conversions

Mrs. van der Vossen *Math 8*

Complete the following table:

Percent	Fraction	Decimal
a) 50%		
b)		0.75
c)	$\frac{4}{5}$	
d) 36%		
e)		0.08
f)	$\frac{11}{100}$	

Percent	Fraction	Decimal
h) 1.5%		
i)		3
j)	$\frac{11}{25}$	
l) $\frac{1}{4}\ \%$		
m) 40%		
n)		0.202

Percent	Fraction	Decimal
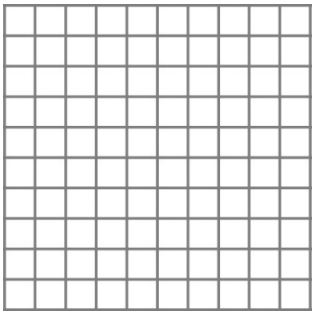		0.44
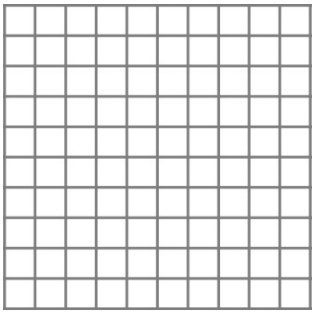	$\frac{3}{10}$	
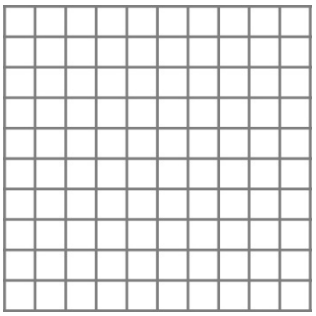		0.67
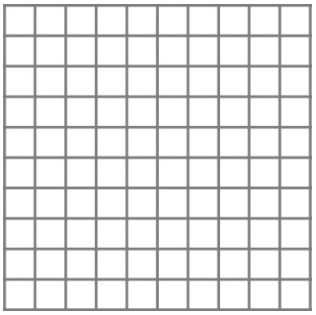	$\frac{13}{50}$	

REMEMBER the fraction shows $\frac{Colored}{total}$ and it is shown in lowest terms!

Percent	Fraction	Decimal
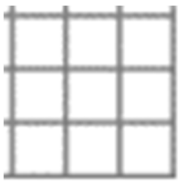	$\frac{5}{9}$	
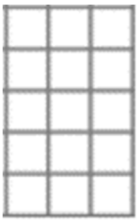		0.4
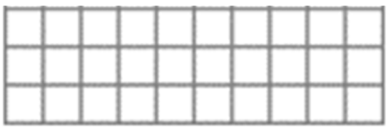	$\frac{5}{6}$	
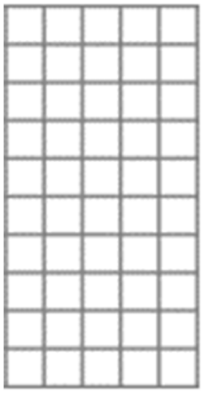		0.44
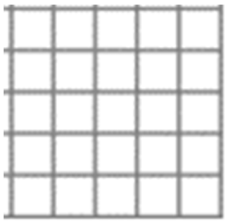		0.8